Tre-Le-Lê Creche Escola Data: 13 /9 /2020

Nome: _____ 1º Ano _____

Estudando em casa de Matemática

1)

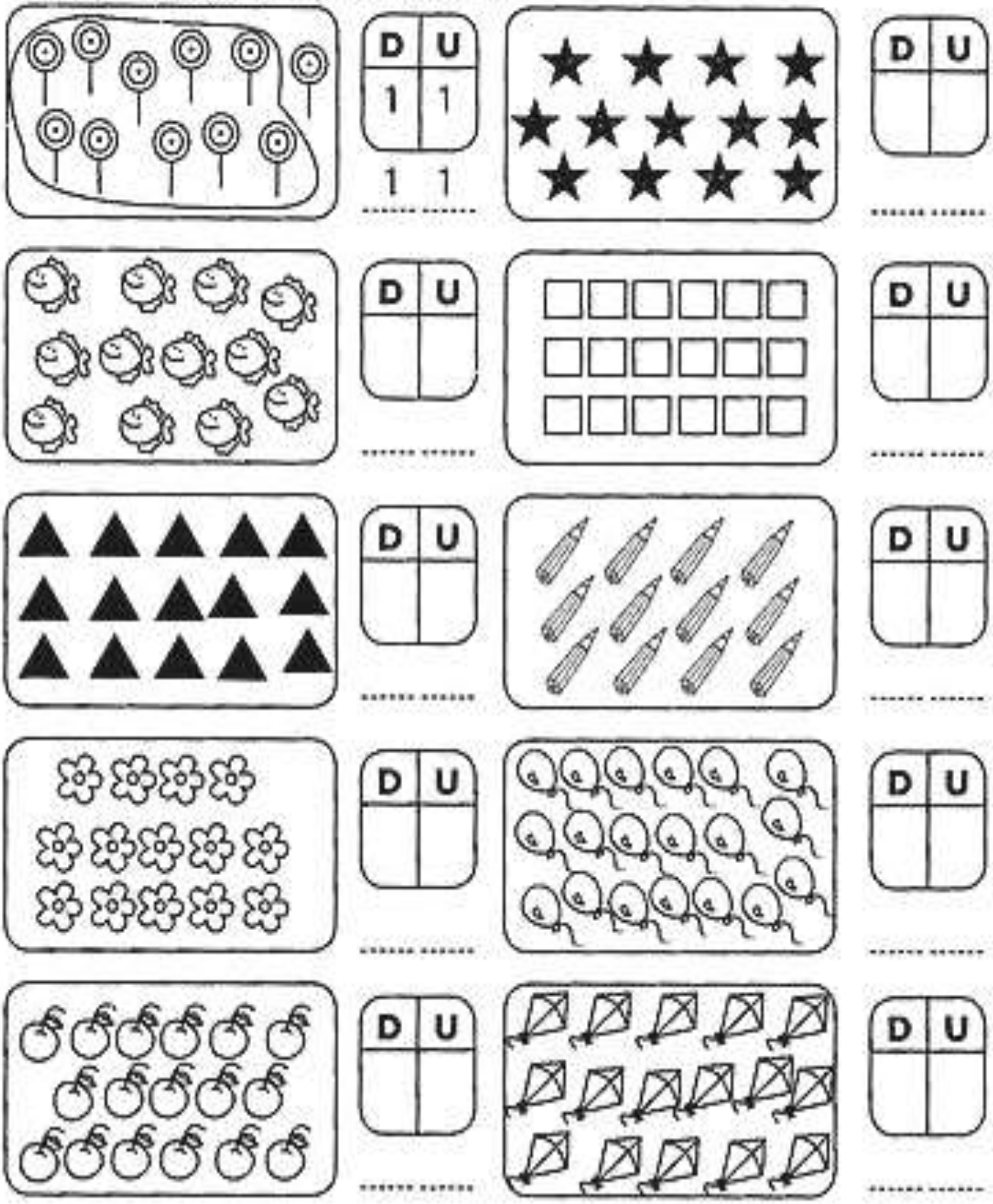

Limite uma dezena em cada quadro. Conte os elementos que sobraram. Depois, escreva os numerais no quadro posicional e no pontilhado. Veja o modelo: