Tre-Le-Lê Creche Escola Data: 22 /9 /2020

Nome: _____ 1º Ano _____

Ficha de aprendizagem de Matemática

1-

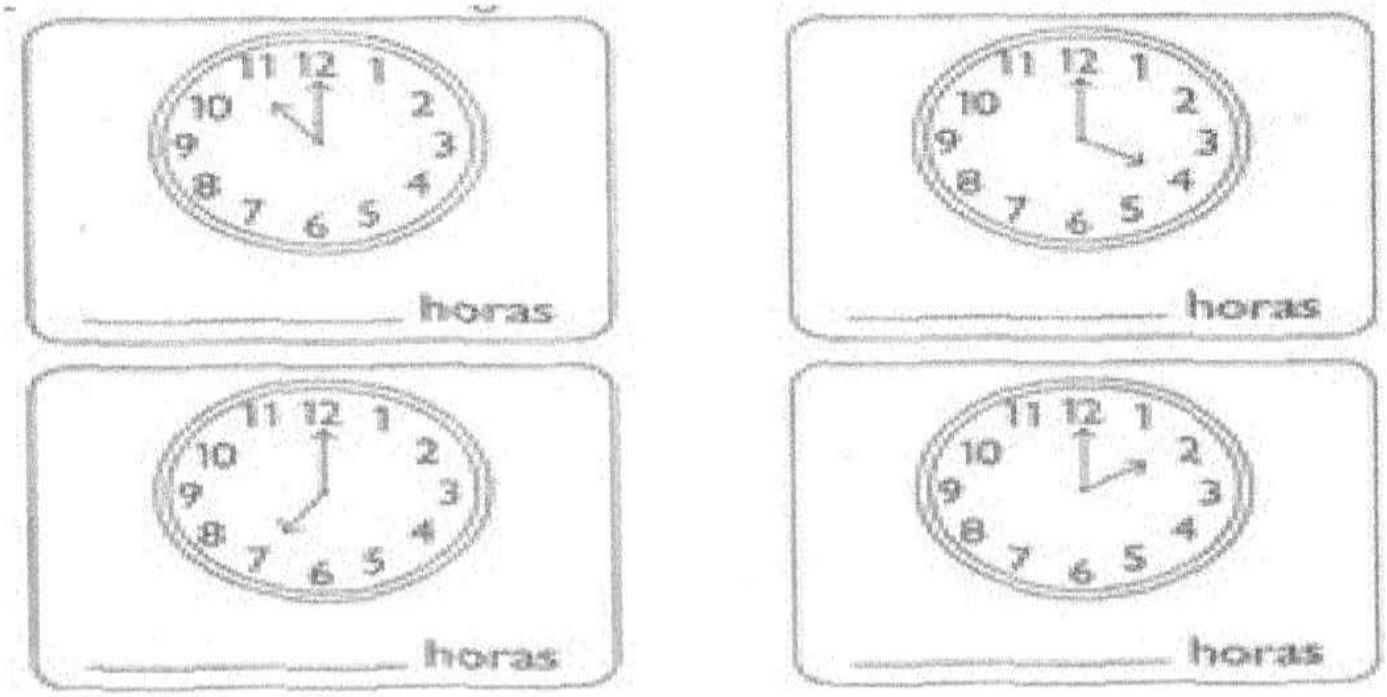

Que horas cada relógio está marcando?

2-

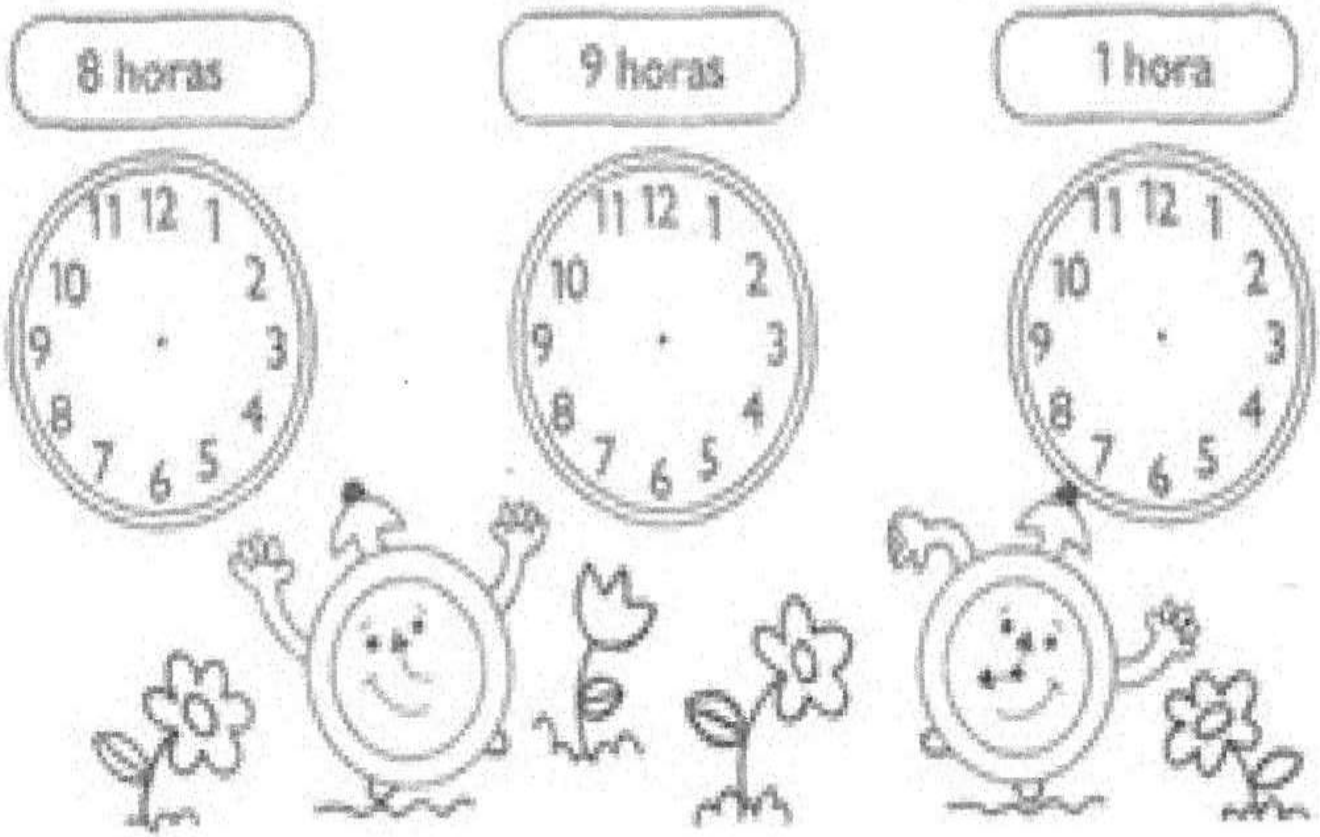

Agora, marque as horas no relógio: